COMPARE 4-DIGIT NUMBERS

GET READY

White Rose Maths

1) Circle the numbers that have 7 thousands.

7,893 792 4,827 7,023

2) Which number is greater, 352 or 250?

3) Use $<$, $>$ or $=$ to compare.

145 ◯ 129

1) Circle the numbers that have 7 thousands.

7,893 792 4,827 7,023

2) Which number is greater, 352 or 250? 352

3) Use < , > or = to compare.

145 > 129

LET'S LEARN

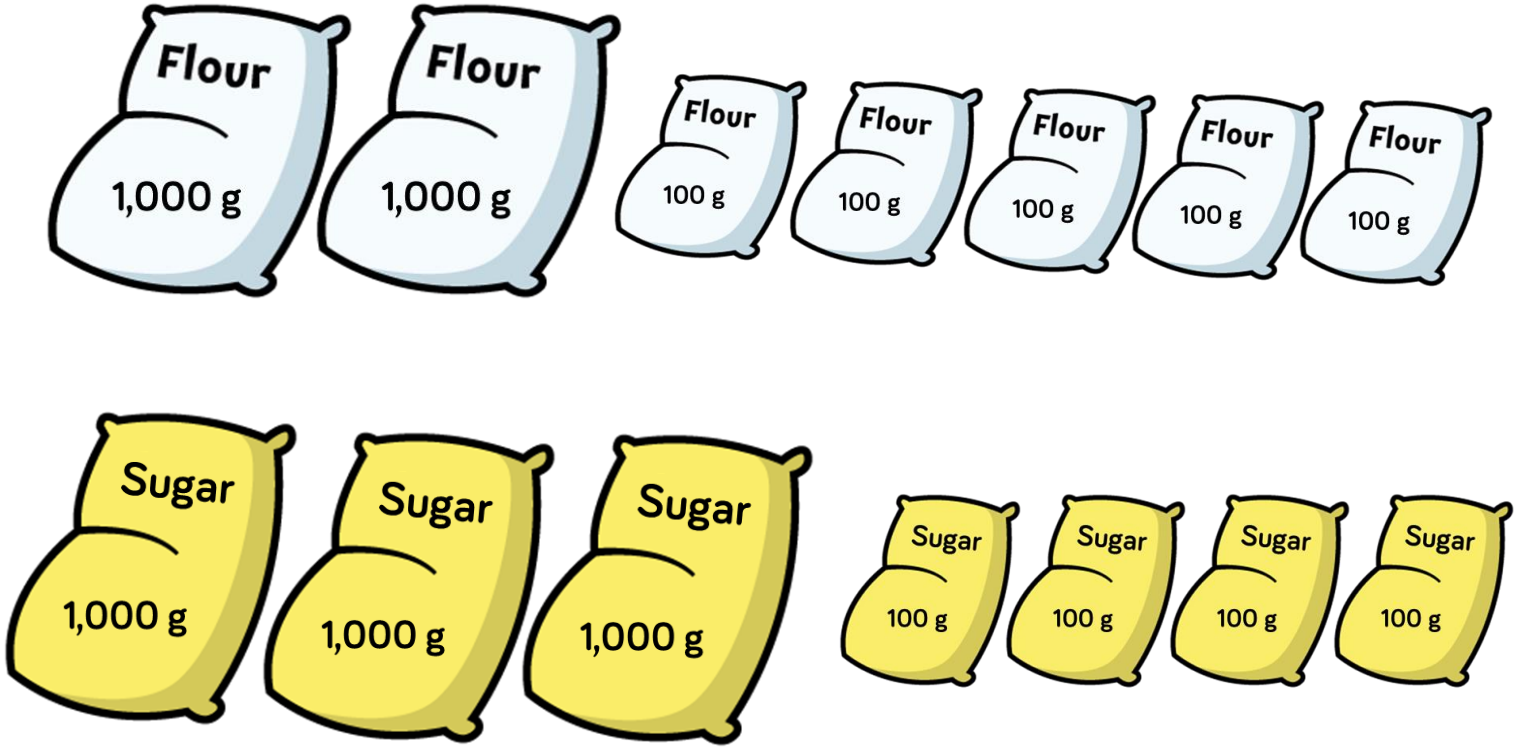

Is there more flour or more sugar?

Th	H	T	O
1,000 1,000	100 100 100 100 100		

2 5 0 0

Th	H	T	O
1,000 1,000 1,000	100 100 100 100		

3 4 0 0

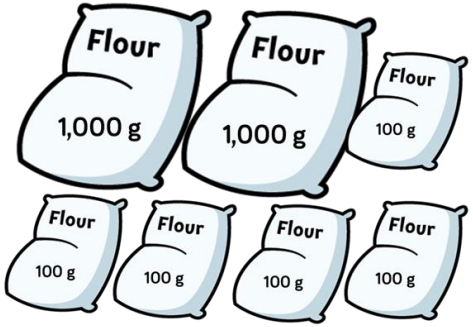

3,400 is greater than 2,500

3,400 > 2,500

There is more sugar than flour.

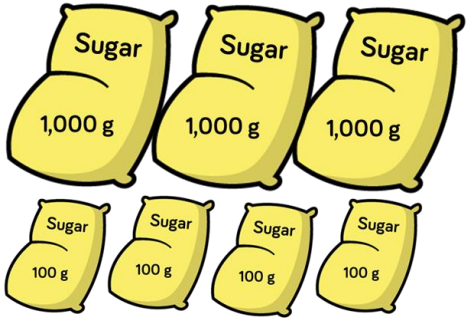

Thousands	Hundreds	Tens	Ones
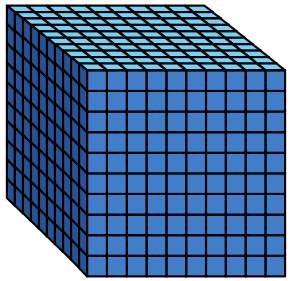	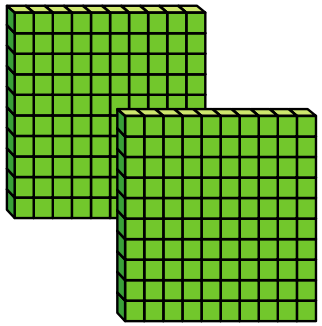	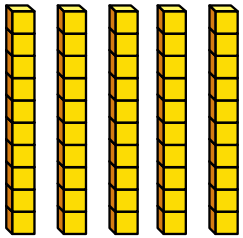	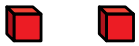

1,236 is less than 1,252

$1{,}236 < 1{,}252$

Thousands	Hundreds	Tens	Ones
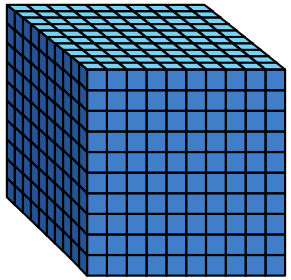	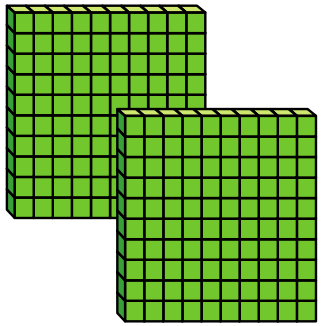	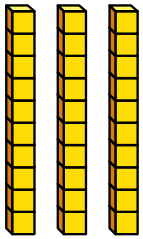	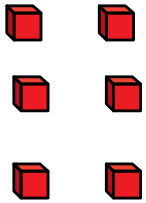
1	2	3	6

YOUR TURN

Have a go at questions 1 – 4 on the worksheet

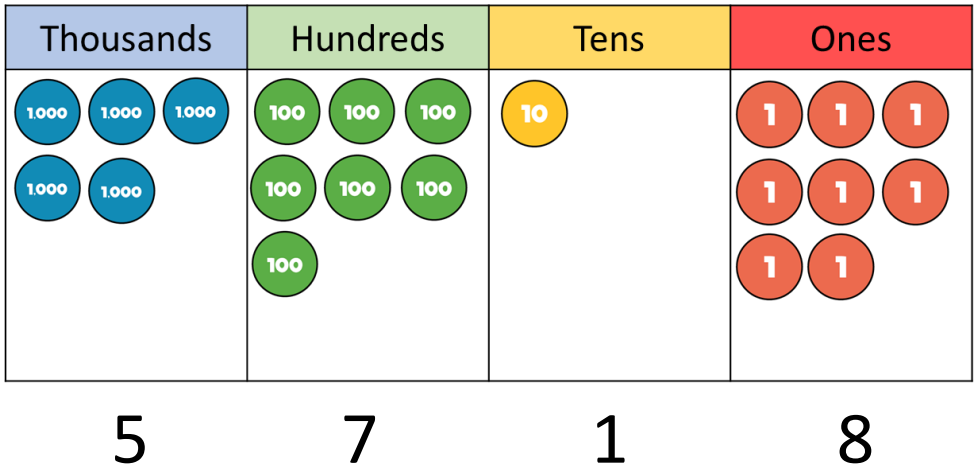

5,718 is greater than 5,518

5,718 is less than 5,718

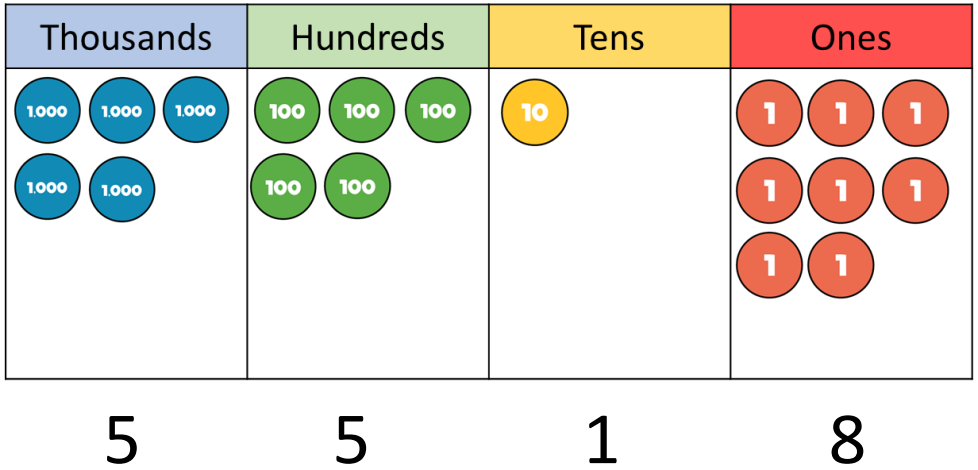

5,718 ≠ 5,718

Complete using < , > or =

Have a think

4 8 2 0 > 4 8 0 2

4 2 2 0 < 4 8 0 2

4 8 0 2 > 4 8 8

YOUR TURN

Have a go at the rest of the worksheet